AP Calculus AB
2014-15 Summer Homework
Unit 2 – Parent Functions

Identifying Parent Functions & Symmetries Assignment

Directions: Identify the parent function and symmetry for each of the pictured graphs.

	Graph	Function	Symmetry
1.	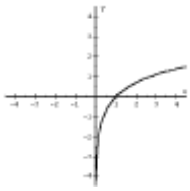		
2.	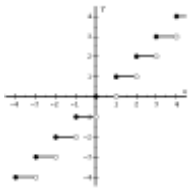		
3.	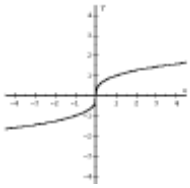		
4.	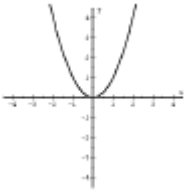		
5.	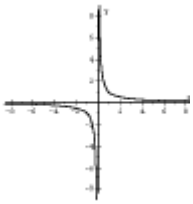		
6.	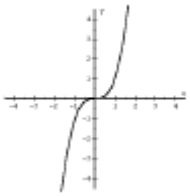		
7.	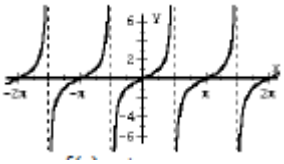		

8.	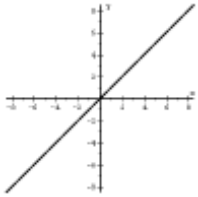		
9.	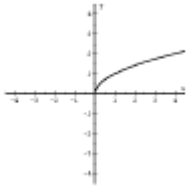		
10.	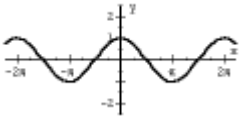		
11.	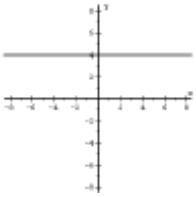		
12.	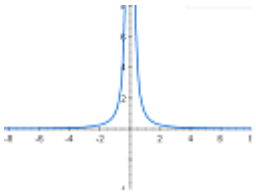		
13.	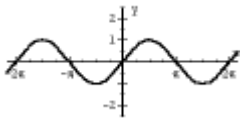		
14.	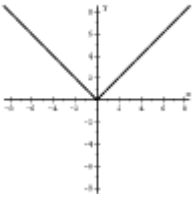		
15.	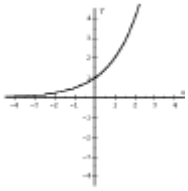		